Department of Primary Industries

Stage 3 Science and Technology Competition

Student learning journal

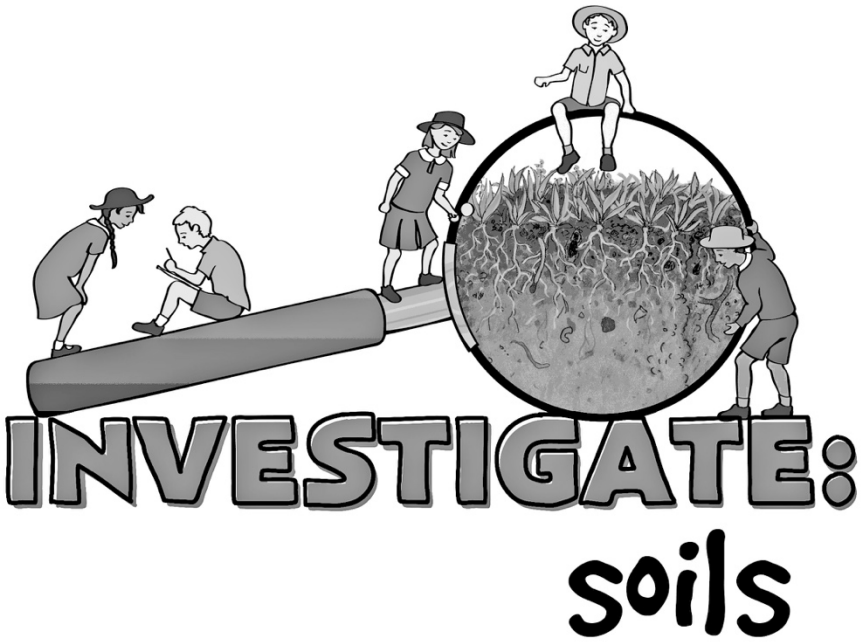

Name:

Soils

What we know about soils:
What we would like to know about soils:
How we are going to find out:
What we learnt:

How soil is created

What surprised me about the video?

_____

_____

_____

_____

Does this change the way that I think about soil?

_____

_____

_____

_____

What does the Earth as an Apple activity demonstrate about soils?

_____

_____

_____

_____

_____

Our soils

What are they like? Initial observations:

_____

_____

_____

Do they appear to be good soils for growing food? Why or why not?

_____

_____

_____

How are they different?

_____

_____

_____

Which soil will be better for the plant? Why?

_____

_____

_____

Soil trial

Draw the set up for the trial.

Make notes of the ways that you have ensured that this is a fair test of the soil quality.

Plant growth observations

Date	Soil 1	Soil 2
Plant growth		
Observations		

Date	Soil 1	Soil 2
Plant growth		
Observations		

Date	Soil 1	Soil 2
Plant growth		
Observations		

INVESTIGATE: soils

Date	Soil 1	Soil 2
Plant growth		
Observations		

Date	Soil 1	Soil 2
Plant growth		
Observations		

Date	Soil 1	Soil 2
Plant growth		
Observations		

INVESTIGATE: soils

Date	Soil 1	Soil 2
Plant growth		
Observations		

Date	Soil 1	Soil 2
Plant growth		
Observations		

Date	Soil 1	Soil 2
Plant growth		
Observations		

Soil colour

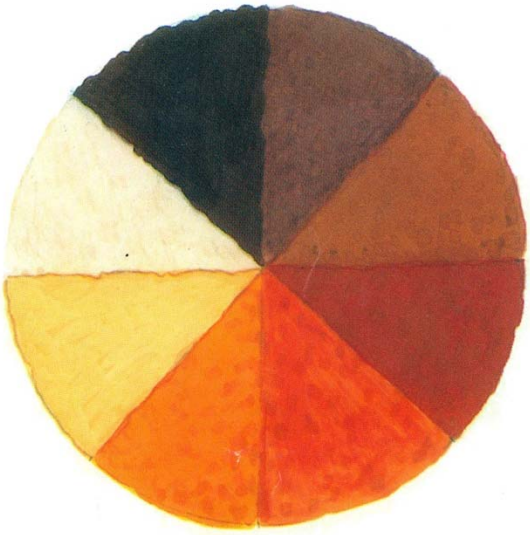

Decide which colours on the chart below are closest to the colour of your soils and mark them on the chart.

colour

Pale colours generally indicate low fertility. Darker colours usually indicate high levels of organic matter. Red colours indicate the presence of oxidised iron (rust) which means the soil is well drained and well structured. White, pale grey and pale green colours may indicate waterlogging. Mottled soil colours may indicate intermittent waterlogging.

What does that mean for your soils?

_____

_____

Which one is a better soil for growing plants if judged by colour alone?

_____

_____

Soil texture

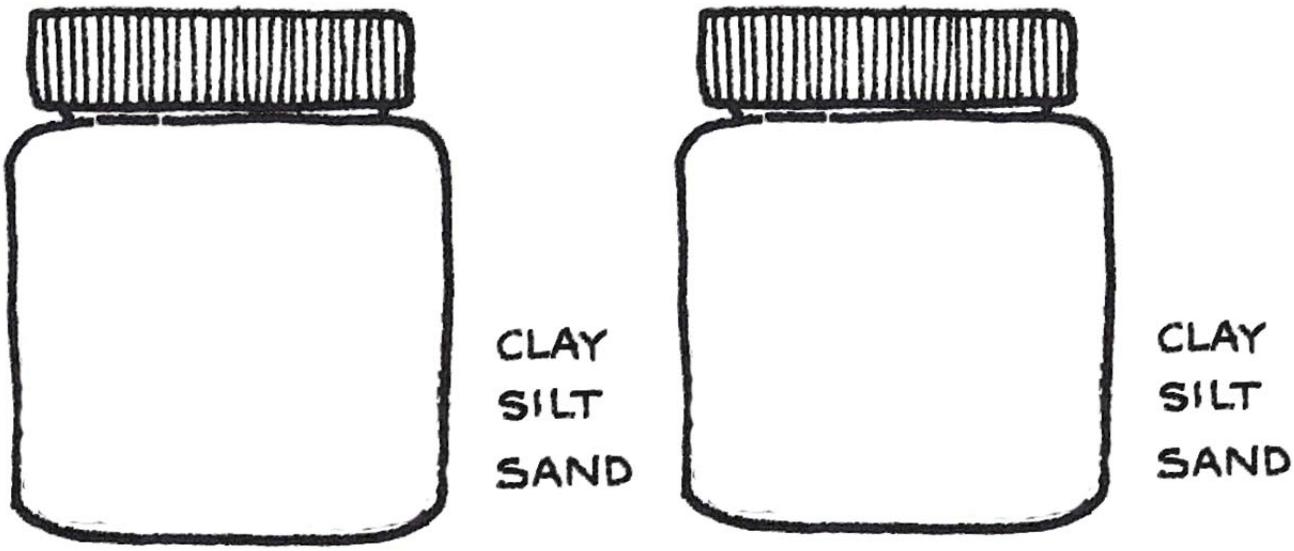

Draw the results of your jar test below and label with the percentages calculated during the activity.

Record the results of your ribbon test here:

_____

_____

What does that mean for your soils?

_____

_____

Which one is a better soil for growing plants if judged by texture alone?

_____

_____

Soil profile

(optional if you have access to the soil in situ)

Record the results of your observation of the soil profile here:

_____

_____

What does that mean for your soils?

_____

_____

Which one is a better soil for growing plants if judged by the soil profile alone?

_____

_____

Soil organisms

Which soil do you predict will have the most soil organism activity?

_____

Record the results of the cotton strip test for soil organism activity here. Which soil had the most activity? Why do you think that is the case?

_____

_____

_____

_____

Soil chemistry

pH

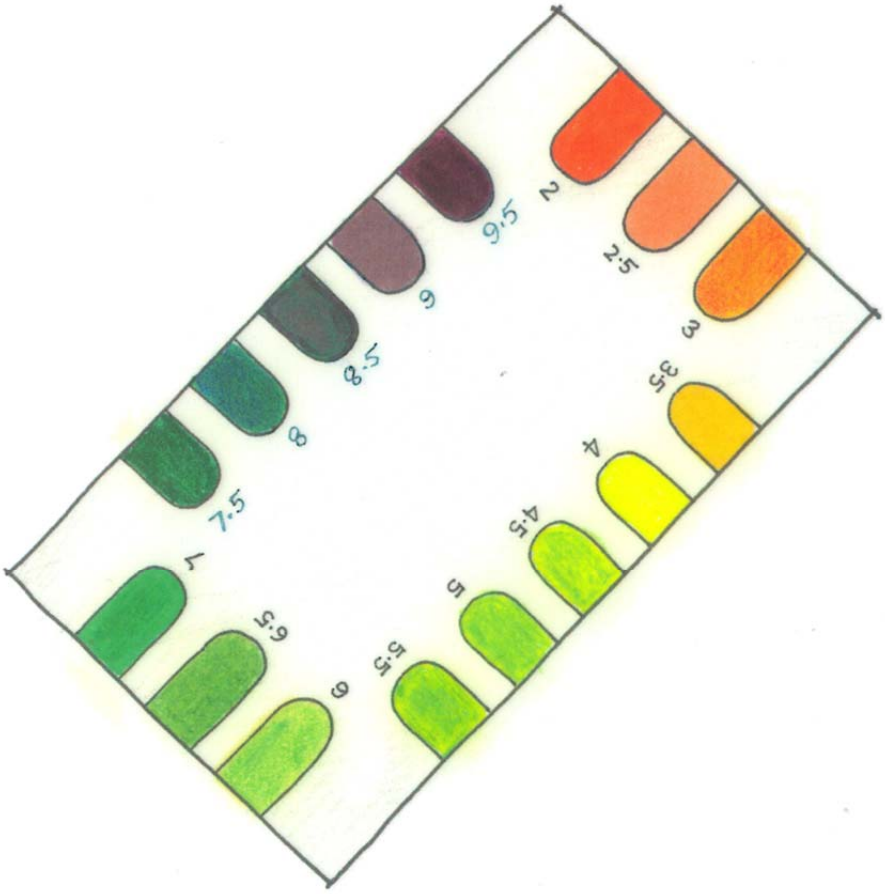

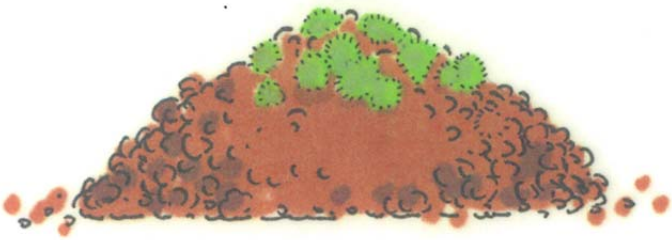

Mark the pH of your soil samples on the card below.

Which of your soil samples has a pH more suited to plant growth?

_____

Soil stability

Draw the results of the soil stability assessment.

Are either of your soils dispersing or slaking soils?

_____

_____

What can you do to improve this soil?

_____

_____

Litter layer

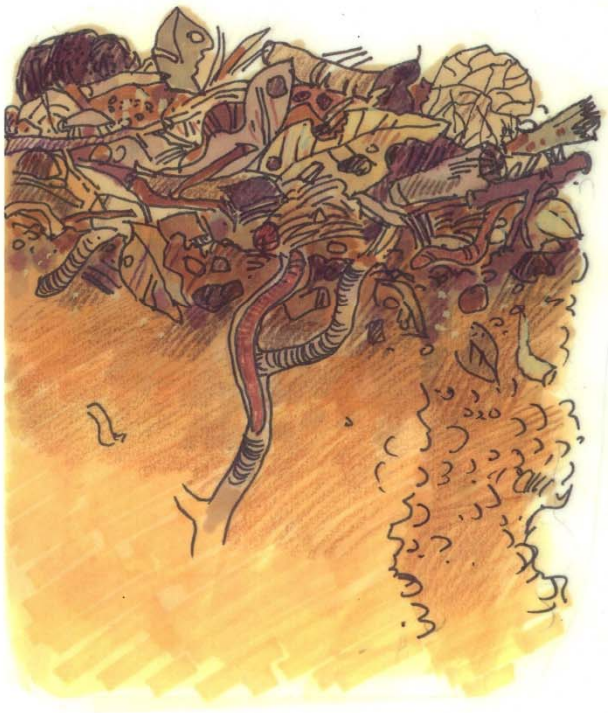

- This layer is found on the surface of the soil.
- It is made up of fresh and decomposed organic material such as leaves and other plant litter.
- The decomposed organic matter gives this layer its dark colour.
- It is usually very fertile because soil organisms feed on the organic matter and release nutrients into the soil.

Organic matter

List some ways that you can improve the organic matter content in your garden soil:

_____

_____

_____

_____

_____

_____

Results

Which of the soils grew and stronger, healthier plants?

_____

Draw the plants and how they look / compare at the end of the trial. Label the drawing, noting what tells you which one is healthier.

Why do you think that is? Look at the soil assessment results and see if you can decide which of the soils characteristics had the greatest effect on plant growth.

_____

_____

_____

Would your soils be good for growing food and fibre on farms? Why or why not?

_____

_____

Report template

Title of Investigation:

_____

Aim:

(What is the purpose of this investigation?)

The aim of the investigation is to_____

_____

_____

Hypothesis:

It is expected that _____

_____

_____

(Include a reason why you believe this will be the case and back it up with scientific understandings)

Variables:

List all the variables (factors that can alter the result of the experiment)
Name the independent variable (this is the factor that you changed):

_____

Name the dependant variable: (this is the variable that you measured and observed)

_____

List the variables that will be kept the same. These are the factors which you will control or keep the same

Controlled variable	How will you ensure it remains unchanged for all situations

Materials:

List the equipment you used

_____

_____

_____

_____

Method:

A step by step list describing how you set up and carried out the experiment. The method should have enough detail that anyone can use it to replicate or copy your experiment.

_____

_____

_____

_____

_____

_____

Diagram:

Include a diagram of how you set up the trial (make sure diagrams are labelled)

Results:

(Write, draw and make tables and graphs or take photos about your observations as you conduct the experiment)

Discussion:

Write a statement to summarise your findings and pose questions eg Why did this happen? Identify experimental errors. Suggest improvements to the procedure

Conclusion

(In sentences form: did the experiment prove what you expected from your hypothesis? Were the techniques very accurate? How could the procedure be improved?)